Name_____ Date_____

More or Less?

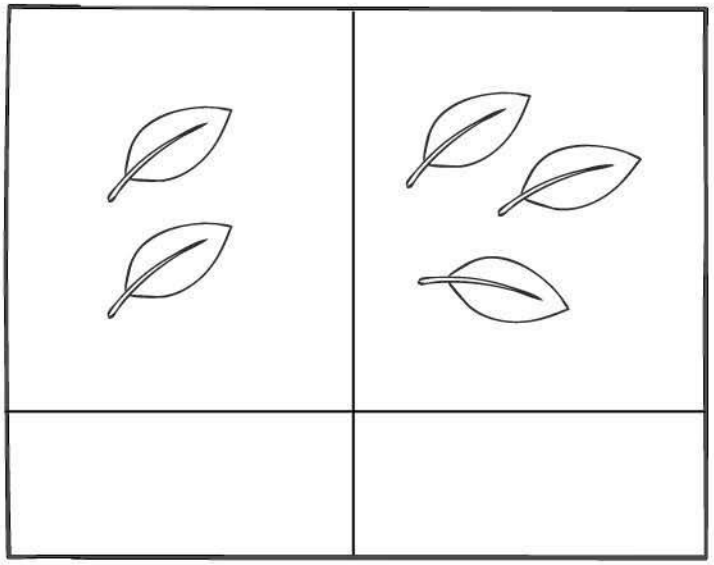

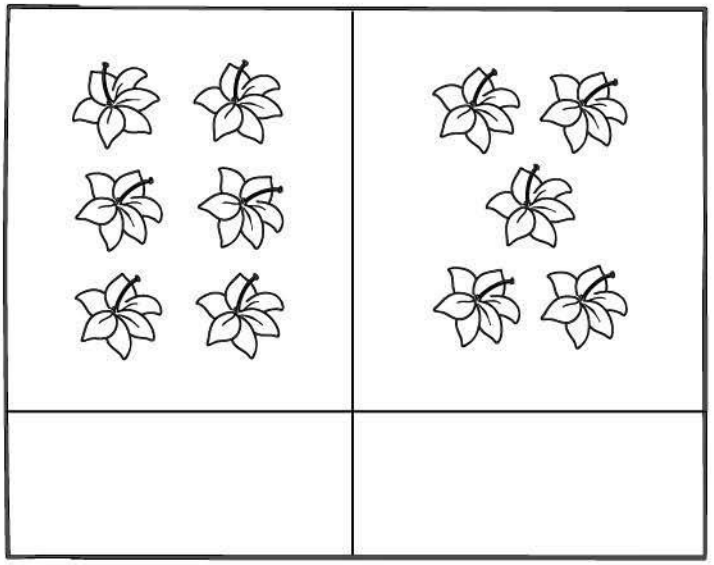

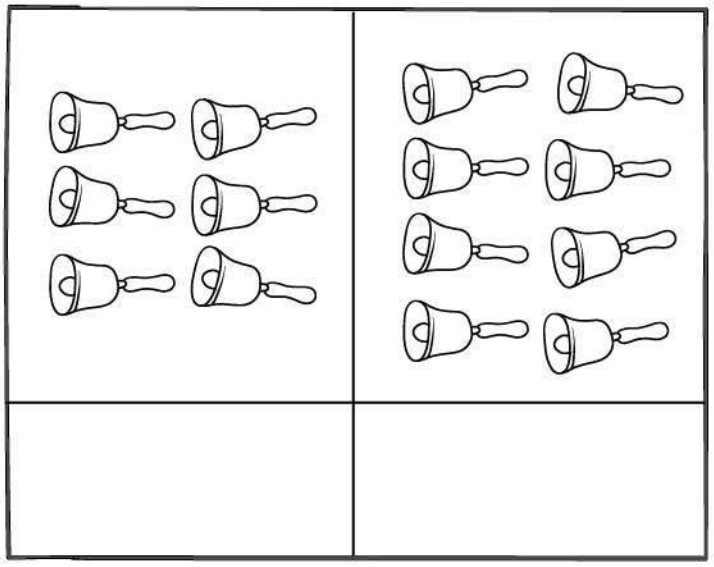

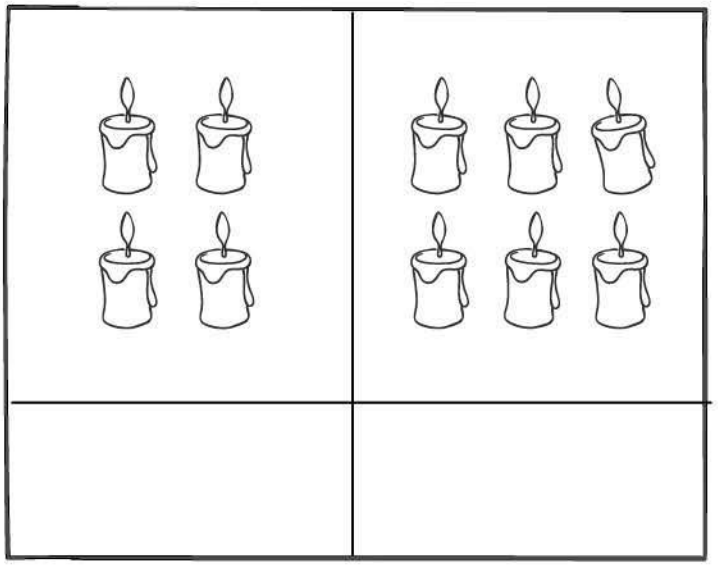

Count the objects in each group. Which is more? Which is less?
Cut and paste the correct words under the objects.

More	More	Less	Less
More	More	Less	Less